Name Date

COUNTING TO 10 SHEET 1

Count the spots on Newton the Number Newt.

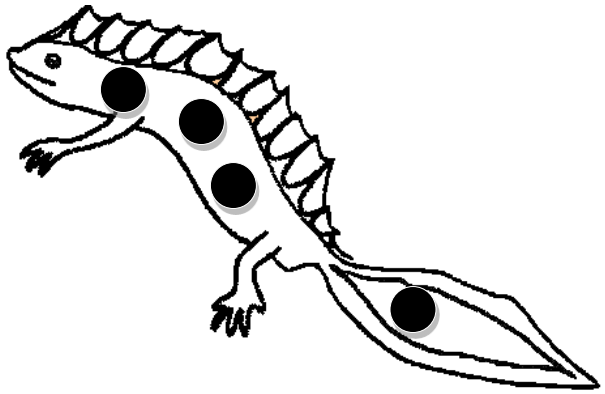

How many spots? ____

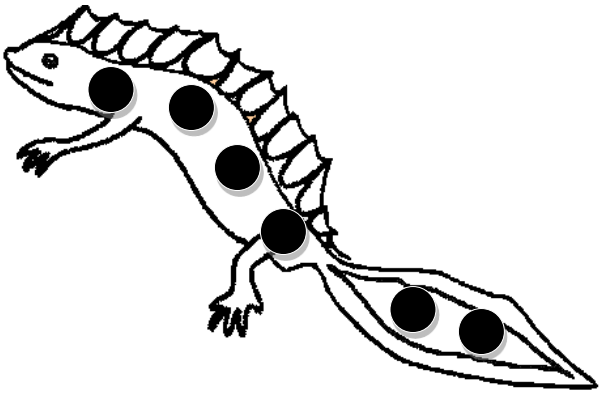

How many spots? ____

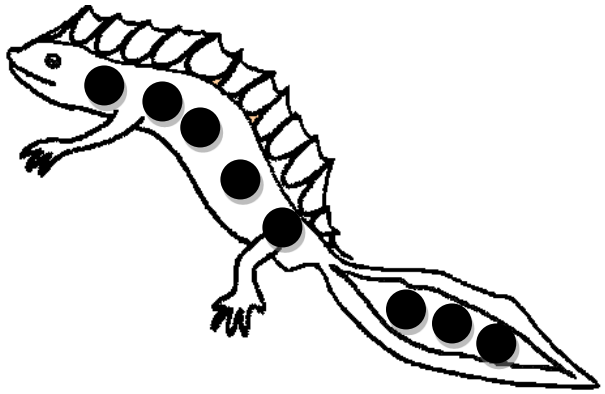

How many spots? ____

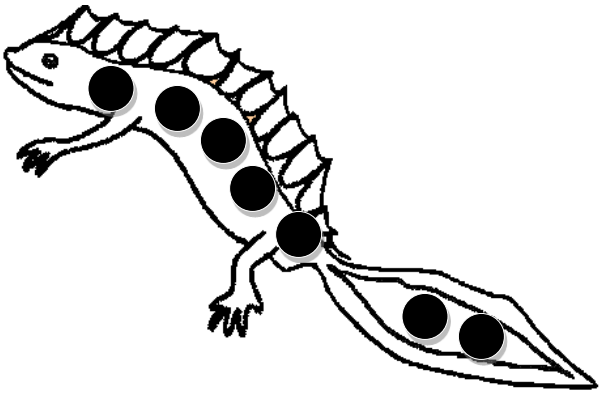

How many spots? ____

Name Date

COUNTING TO 10 SHEET 1 ANSWERS

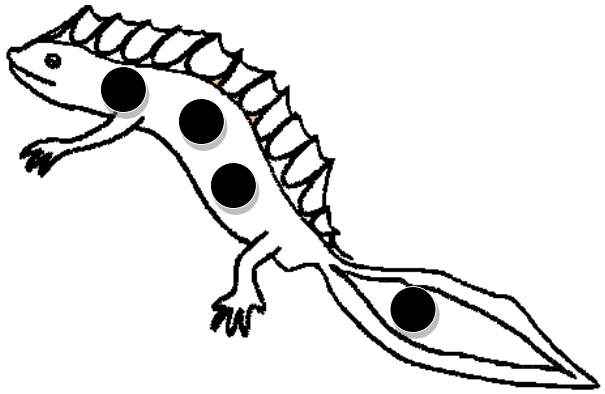

Count the spots on Newton the Number Newt.

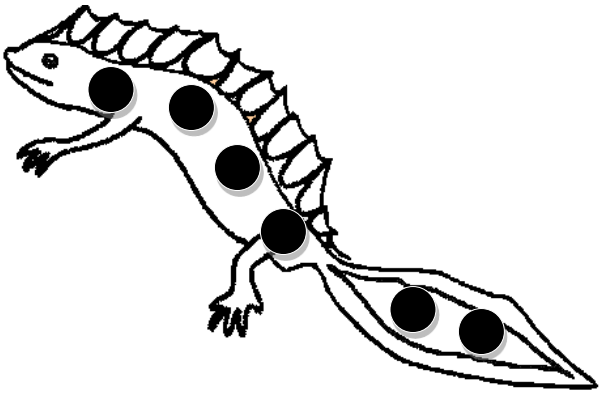

How many spots? 4

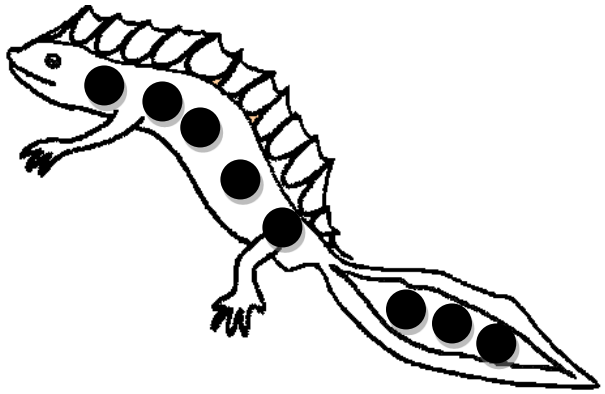

How many spots? 6

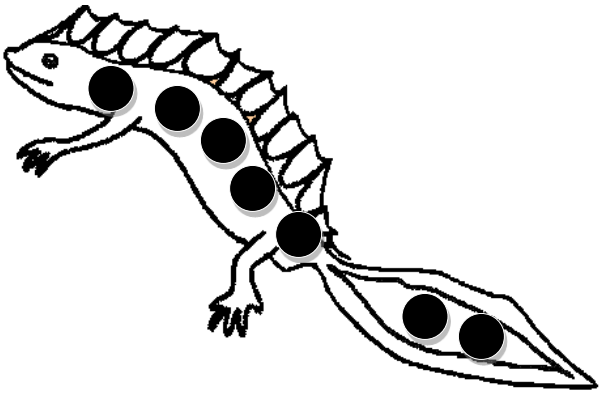

How many spots? 8

How many spots? 7