# Telling time - quarter hours

## Grade 1 Time Worksheet

Write the time below each clock.

1. 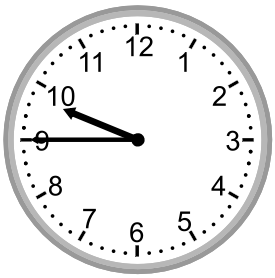

2. 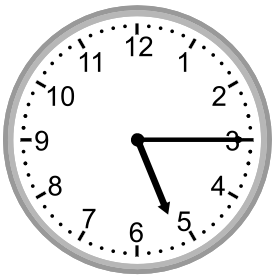

3. 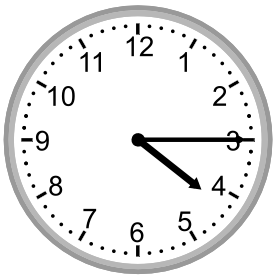

4. 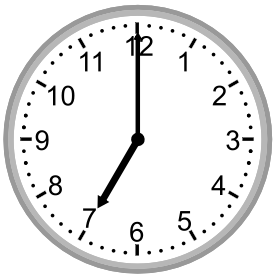

5. 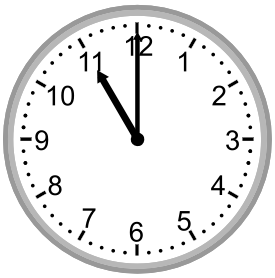

6. 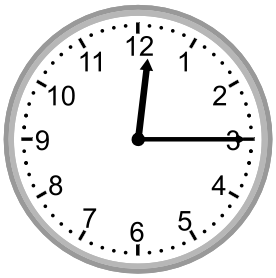

7. 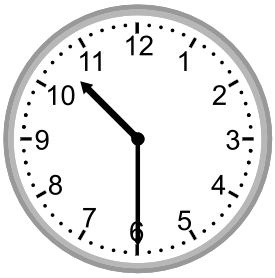

8. 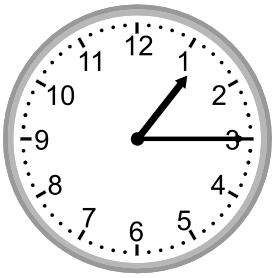

9. 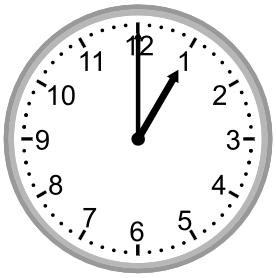

# Telling time - quarter hours

## Grade 1 Time Worksheet

Write the time below each clock.

1. 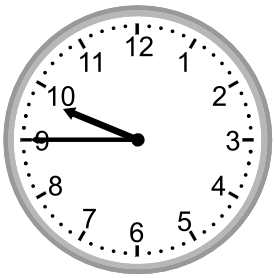

9:45

2. 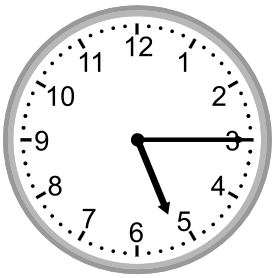

5:15

3. 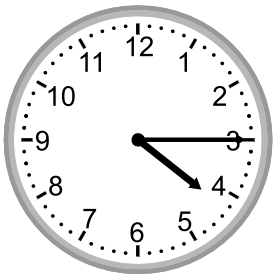

4:15

4. 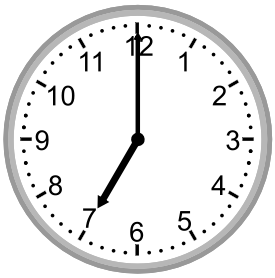

7:00

5. 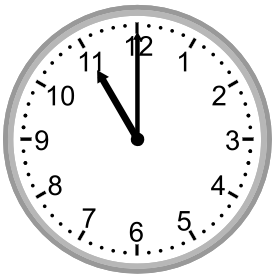

11:00

6. 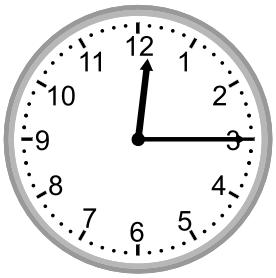

12:15

7. 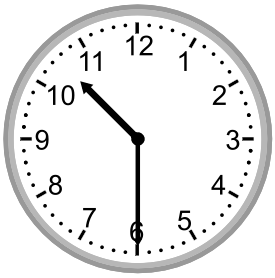

10:30

8. 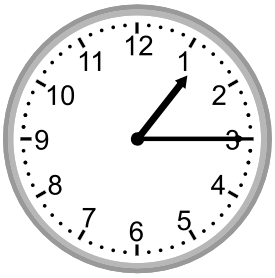

1:15

9. 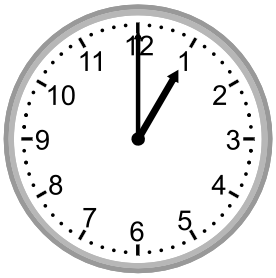

1:00