Telling time - quarter hours

Grade 1 Time Worksheet

Write the time below each clock.

1.

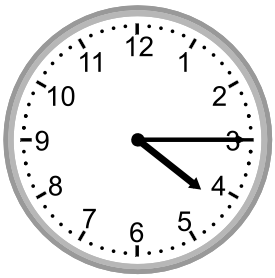

2.

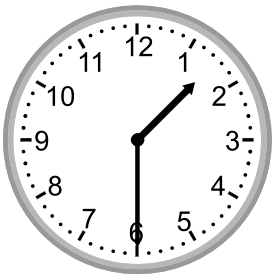

3.

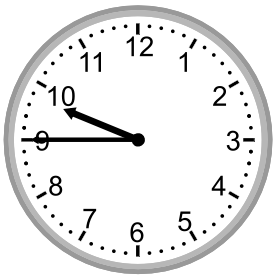

4.

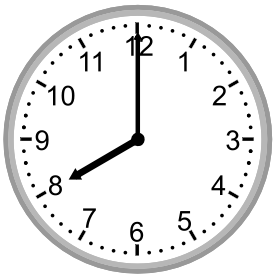

5.

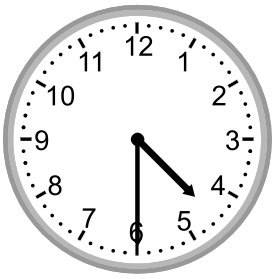

6.

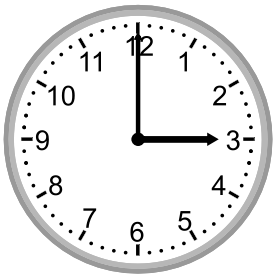

7.

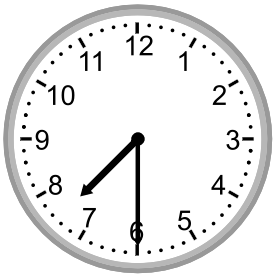

8.

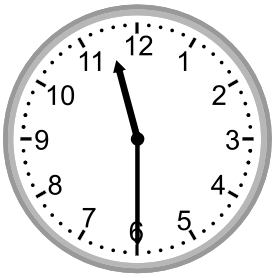

9.

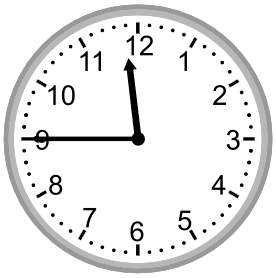

Telling time - quarter hours

Grade 1 Time Worksheet

Write the time below each clock.

1.

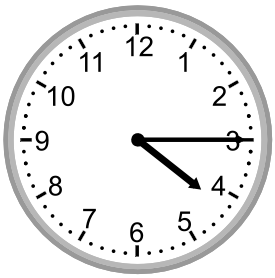

4:15

2.

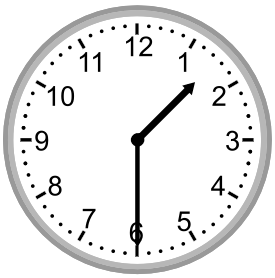

1:30

3.

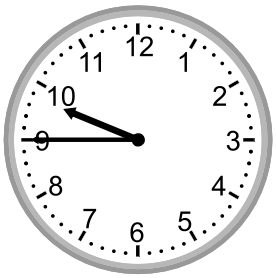

9:45

4.

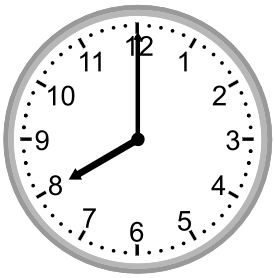

8:00

5.

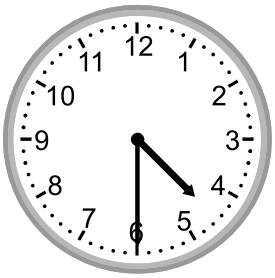

4:30

6.

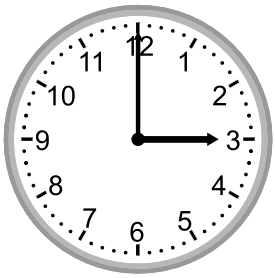

3:00

7.

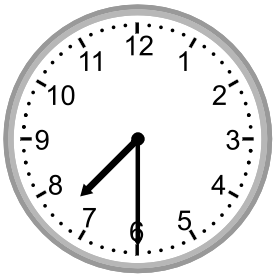

7:30

8.

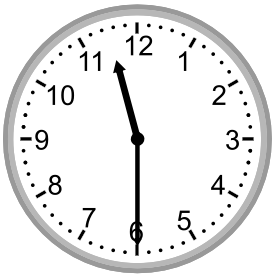

11:30

9.

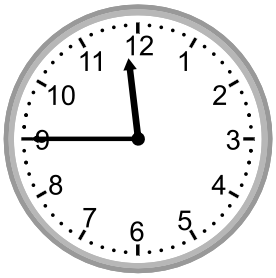

11:45