# Compare fractions (same denominators)

Grade 2 Fractions Worksheet

Circle the fractions that are **GREATER**.

| | | | |
|---|---|---|---|
| 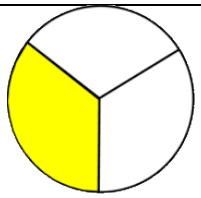 $\frac{1}{3}$ | 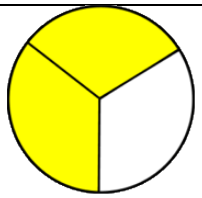 $\frac{2}{3}$ | 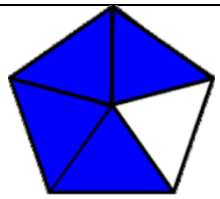 $\frac{4}{5}$ | 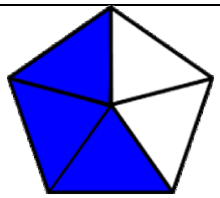 $\frac{3}{5}$ |
| 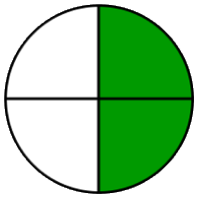 $\frac{2}{4}$ | 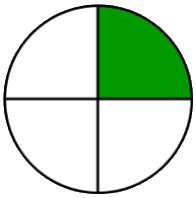 $\frac{1}{4}$ | 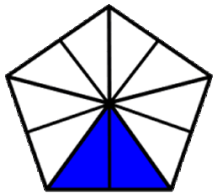 $\frac{2}{10}$ | 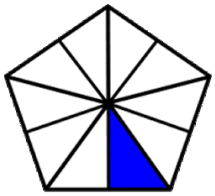 $\frac{1}{10}$ |

Circle the fractions that are **SMALLER**.

| | | | |
|---|---|---|---|
| 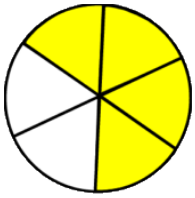 $\frac{4}{6}$ | 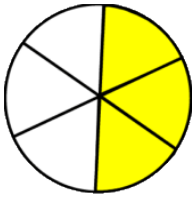 $\frac{3}{6}$ | 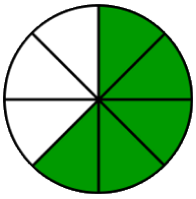 $\frac{5}{8}$ | 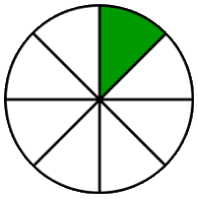 $\frac{1}{8}$ |
| 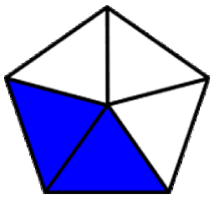 $\frac{2}{5}$ | 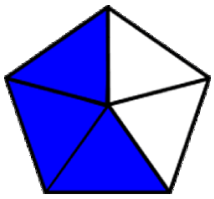 $\frac{3}{5}$ | 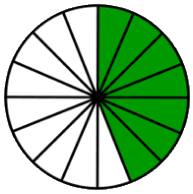 $\frac{7}{16}$ | 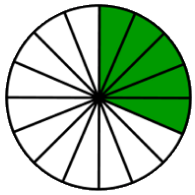 $\frac{5}{16}$ |

## Answers

Circle the fractions that are **GREATER**.

| | | | |
|---|---|---|---|
| $\frac{1}{3}$ | $\frac{2}{3}$ | $\frac{4}{5}$ | $\frac{3}{5}$ |
| $\frac{2}{4}$ | $\frac{1}{4}$ | $\frac{2}{10}$ | $\frac{1}{10}$ |

Circle the fractions that are **SMALLER**.

| | | | |
|---|---|---|---|
| $\frac{4}{6}$ | $\frac{3}{6}$ | $\frac{5}{8}$ | $\frac{1}{8}$ |
| $\frac{2}{5}$ | $\frac{3}{5}$ | $\frac{7}{16}$ | $\frac{5}{16}$ |