Identify fractions

Grade 2 Fractions Worksheet

Color the shapes according to the fractions below each shape.

$\frac{1}{3}$	$\frac{2}{3}$	$\frac{2}{3}$
$\frac{3}{4}$	$\frac{1}{4}$	$\frac{1}{4}$
$\frac{1}{8}$	$\frac{3}{8}$	$\frac{5}{8}$

Answers

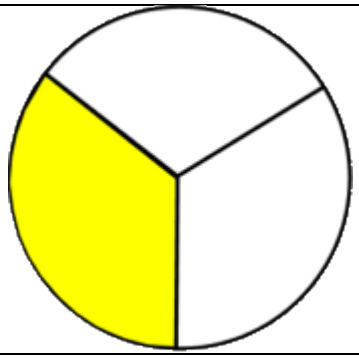	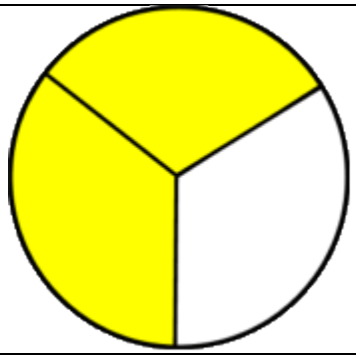	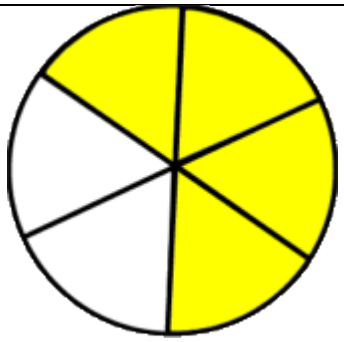
$\frac{1}{3}$	$\frac{2}{3}$	$\frac{2}{3}$
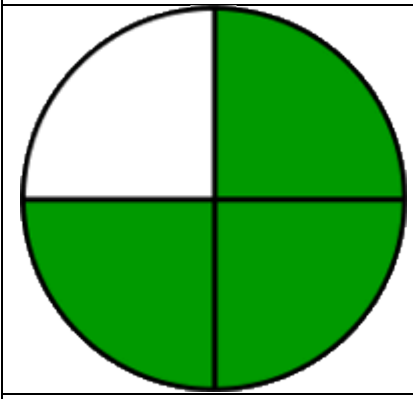	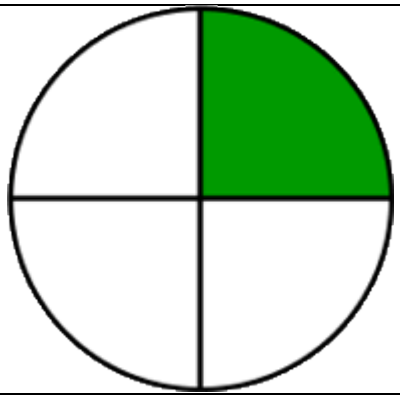	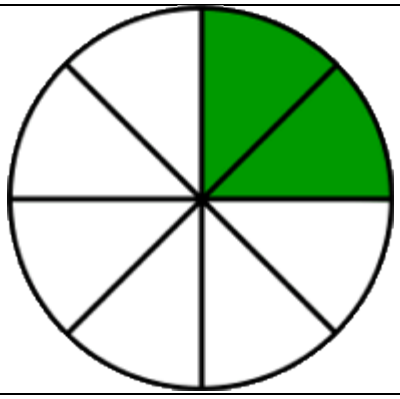
$\frac{3}{4}$	$\frac{1}{4}$	$\frac{1}{4}$
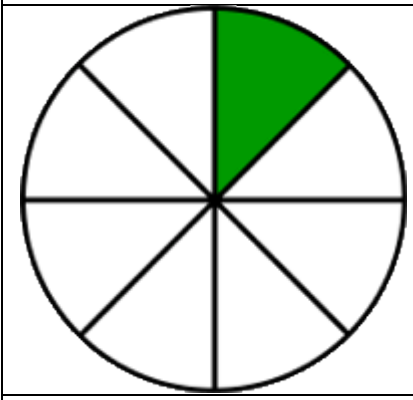	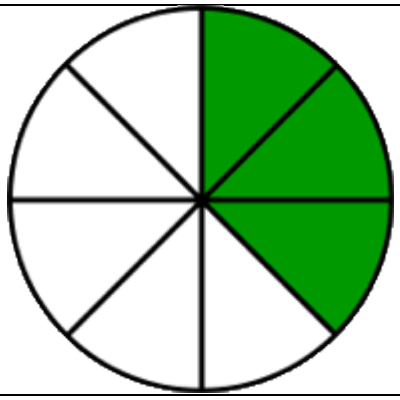	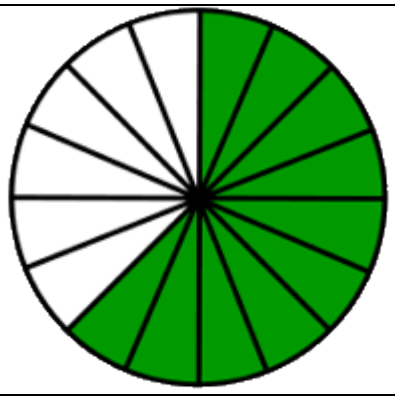
$\frac{1}{8}$	$\frac{3}{8}$	$\frac{5}{8}$