Units of length (inches, feet & yards)

Grade 2 Measurement Worksheet

Circle the proper unit “inches”, “feet”, or “yards” for each object.

Length of a pencil	Length of track	Height of a candlestick
inches / feet / yards	inches / feet / yards	inches / feet / yards

Width of a shirt	Height of a building	Height of a fridge
inches / feet / yards	inches / feet / yards	inches / feet / yards

Width of a bookcase	Length of a soccer field	Width of a book
inches / feet / yards	inches / feet / yards	inches / feet / yards

© www.k5learning.com

Answers

Length of a pencil	Length of track	Height of a candlestick
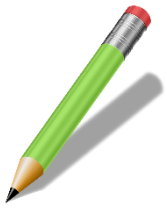	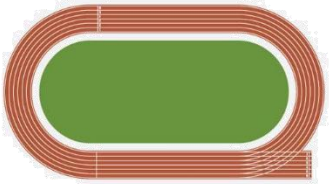	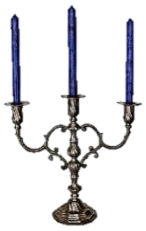
inches / feet / yards	inches / feet / yards	inches / feet / yards

Width of a shirt	Height of a building	Height of a fridge
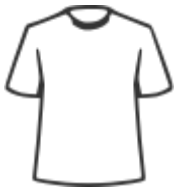	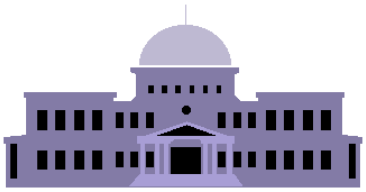	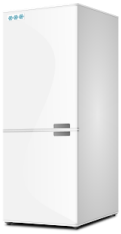
inches / feet / yards	inches / feet / yards	inches / feet / yards

Width of a bookcase	Length of a soccer field	Width of a book
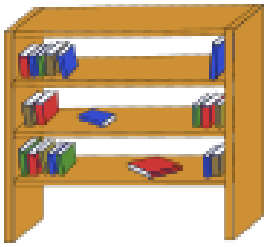	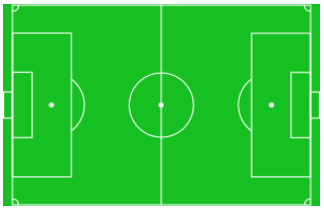	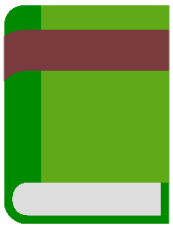
inches / feet / yards	inches / feet / yards	inches / feet / yards

© www.k5learning.com