Telling time - 5 minute intervals

Grade 2 Time Worksheet

Write the time below each clock.

1.

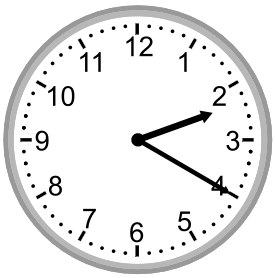

2.

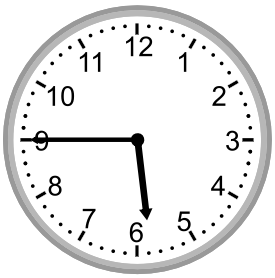

3.

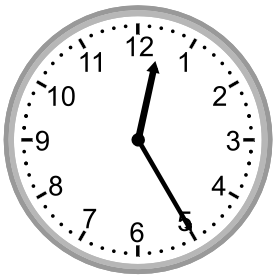

4.

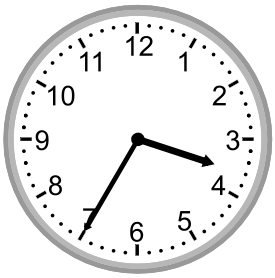

5.

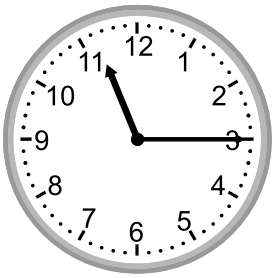

6.

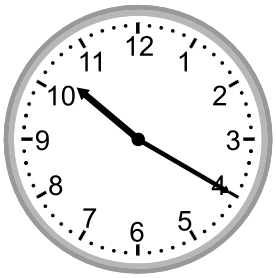

7.

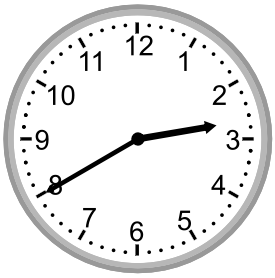

8.

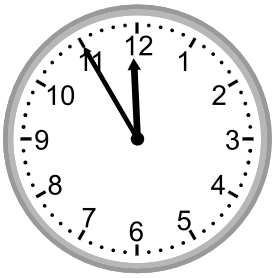

9.

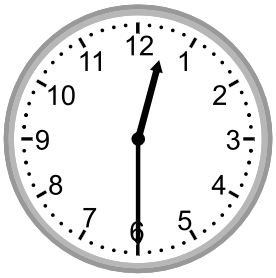

© www.k5learning.com

Telling time - 5 minute intervals

Grade 2 Time Worksheet

Write the time below each clock.

1.

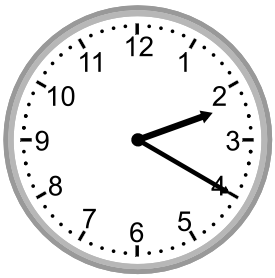

2:20

2.

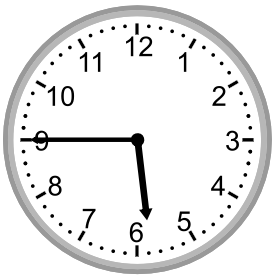

5:45

3.

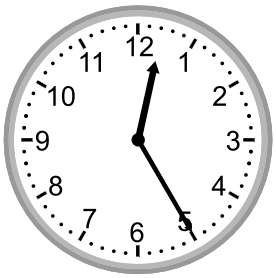

12:25

4.

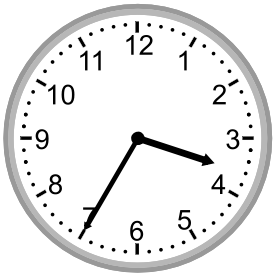

3:35

5.

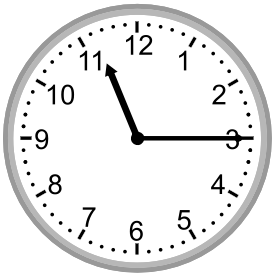

11:15

6.

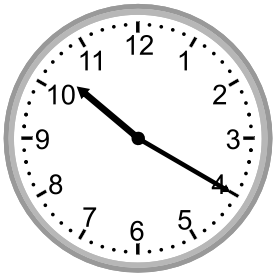

10:20

7.

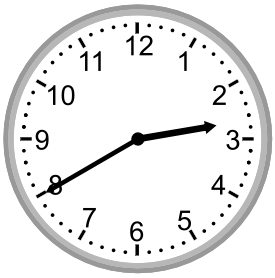

2:40

8.

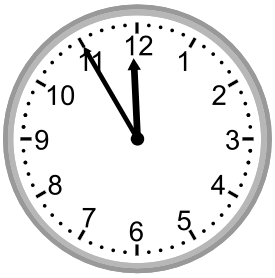

11:55

9.

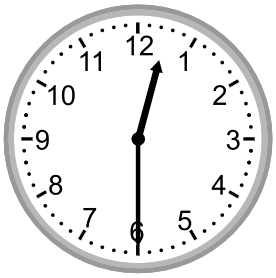

12:30

© www.k5learning.com