Name Date

SPOT THE TRANSFORMATION SHEET 1

Circle the correct word which describes how the 1st shape has been transformed to the 2nd shape in just one transformation.

There is more than one correct answer for some of the transformations.

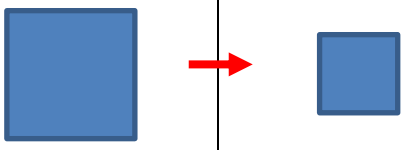		enlarged reduced flipped rotated
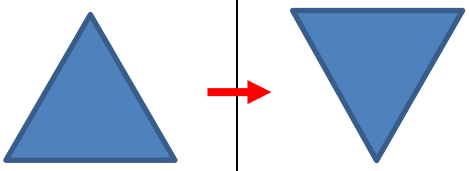		enlarged reduced flipped rotated
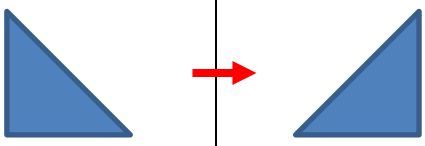		enlarged reduced flipped rotated
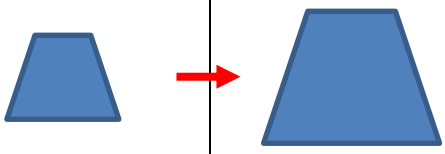		enlarged reduced flipped rotated
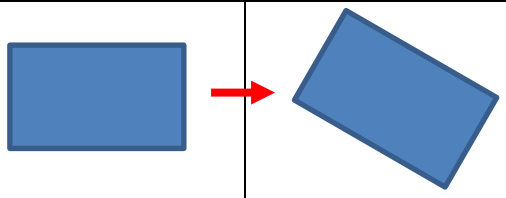		enlarged reduced flipped rotated
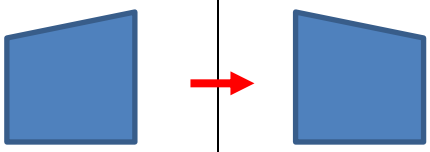		enlarged reduced flipped rotated
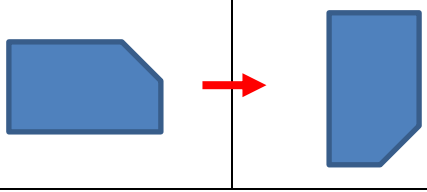		enlarged reduced flipped rotated

Name Date

SPOT THE TRANSFORMATION SHEET 1 ANSWERS

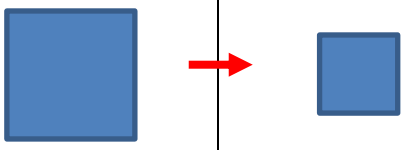		enlarged **reduced** flipped rotated
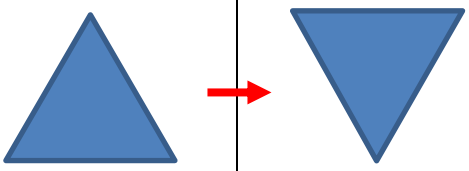		enlarged reduced **flipped** **rotated**
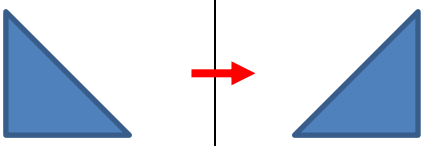		enlarged reduced **flipped** **rotated**
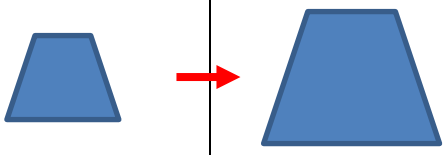		**enlarged** reduced flipped rotated
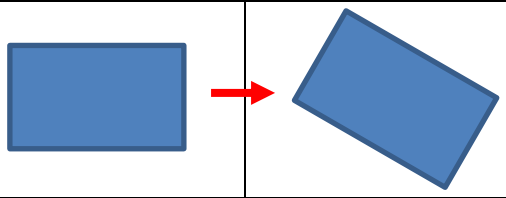		enlarged reduced flipped **rotated**
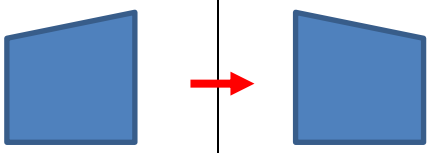		enlarged reduced **flipped** rotated
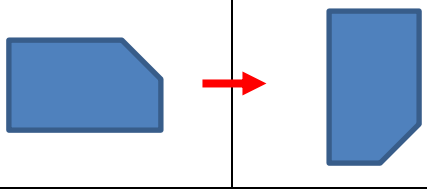		enlarged reduced flipped **rotated**